
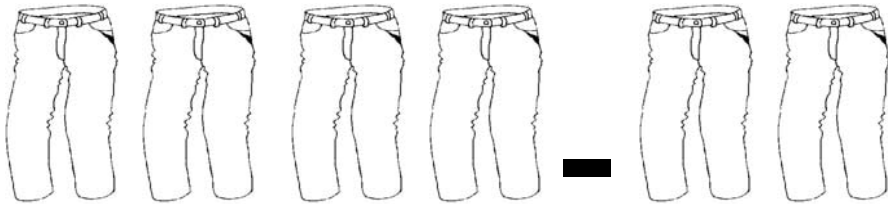


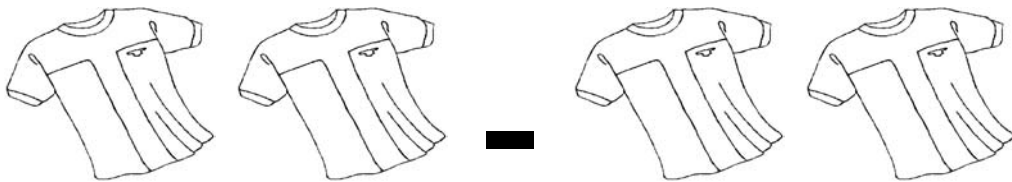
## Subtracting - Clothes



$$3 - 1 = \underline{\quad}$$



$$4 - 2 = \underline{\quad}$$



$$2 - 2 = \underline{\quad}$$