Counting – Halloween

Directions: Count the pictures in each section. How many are there?

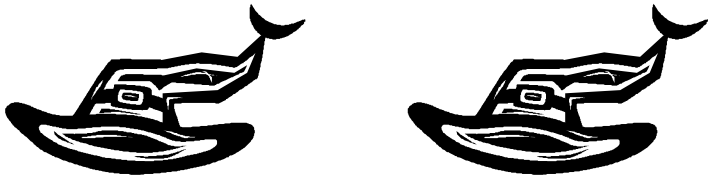	_____
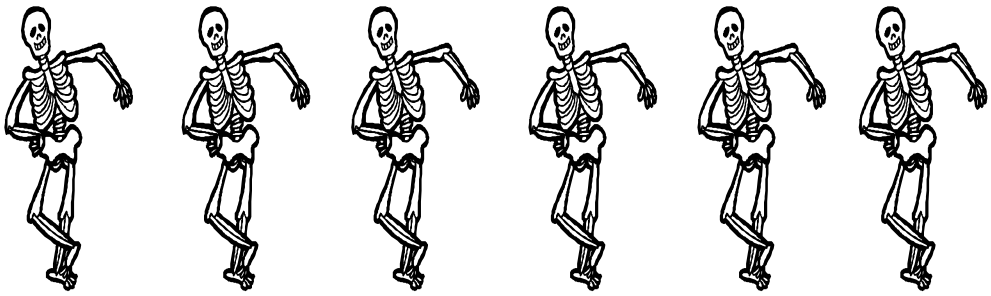	_____
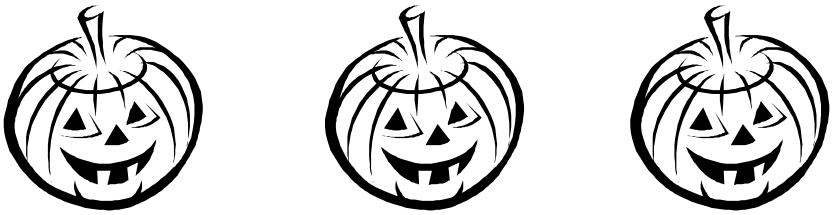	_____
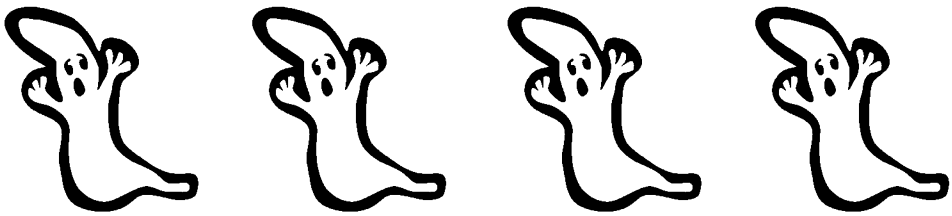	_____
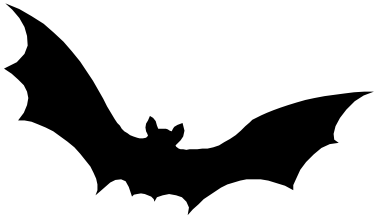	_____