Counting – Sports

Directions: Count the sports items in each section. How many are there?

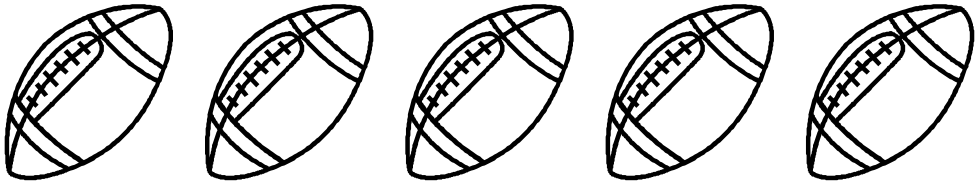	_____
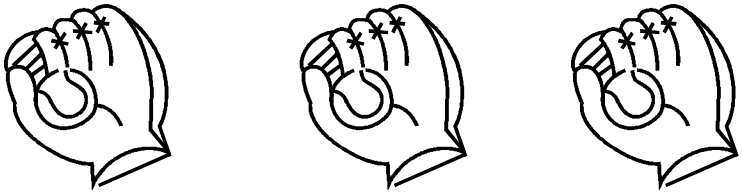	_____
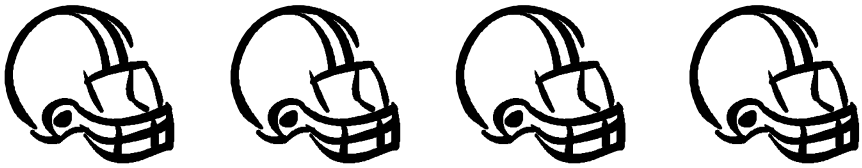	_____
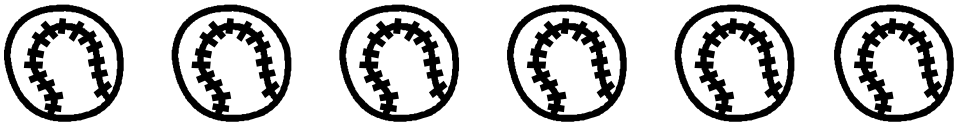	_____
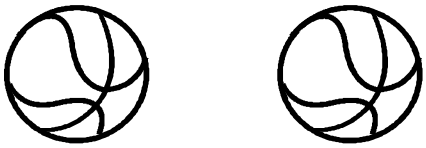	_____
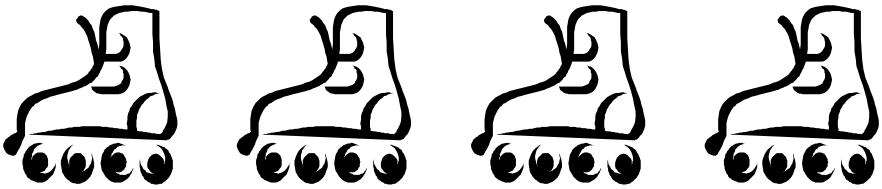	_____