Counting – Food

Directions: In each row, count the food items. How many pictures are there?

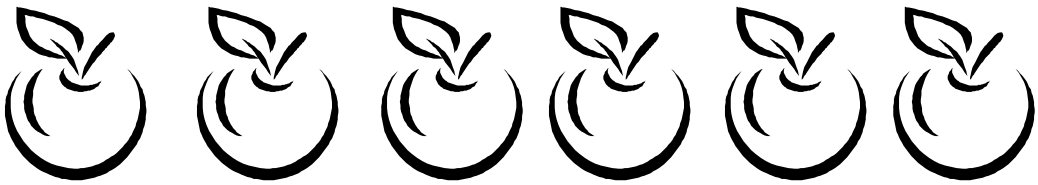	_____
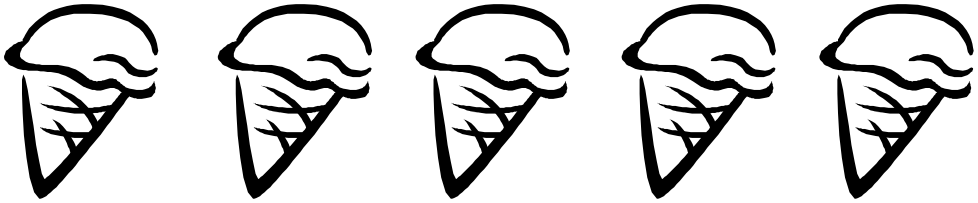	_____
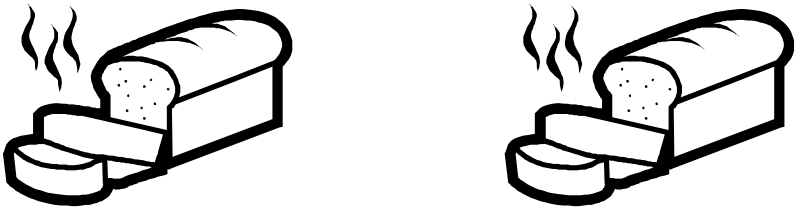	_____
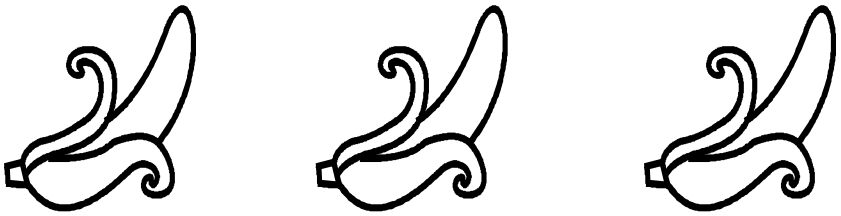	_____
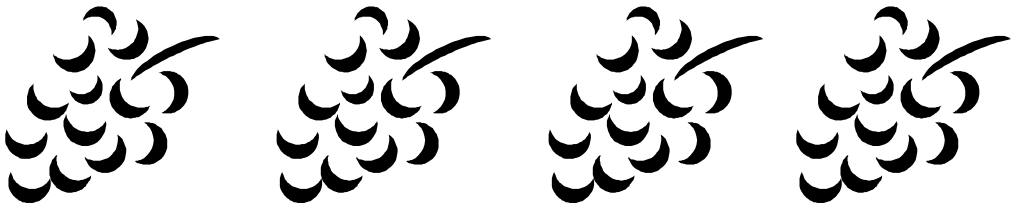	_____