# Counting – Animals

**Directions**: Count the animals in each row. How many are there?

| | |
|---|---|
| 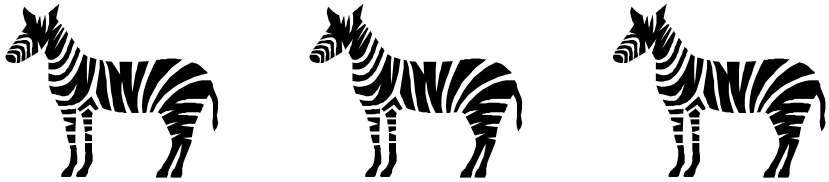 | _____ |
| 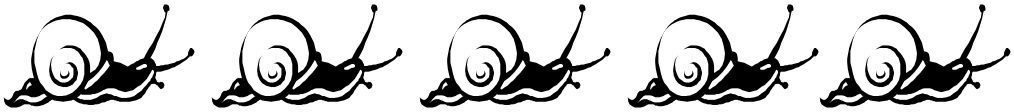 | _____ |
| 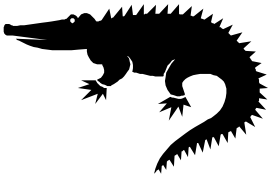 | _____ |
| 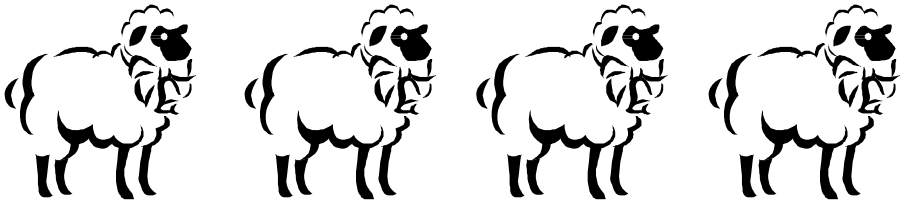 | _____ |
| 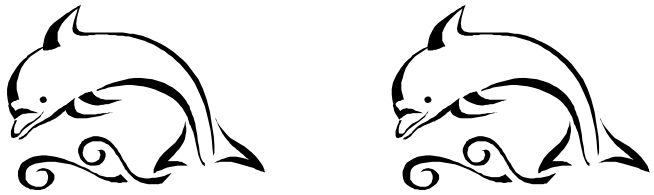 | _____ |
| 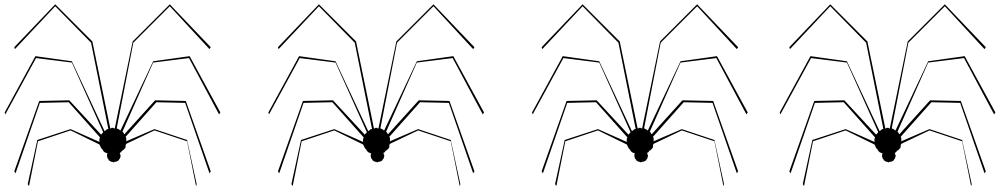 | _____ |