Counting – Animals

Directions: In each row, count the animals. How many are there?

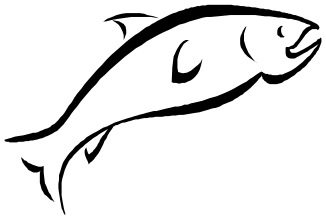	_____
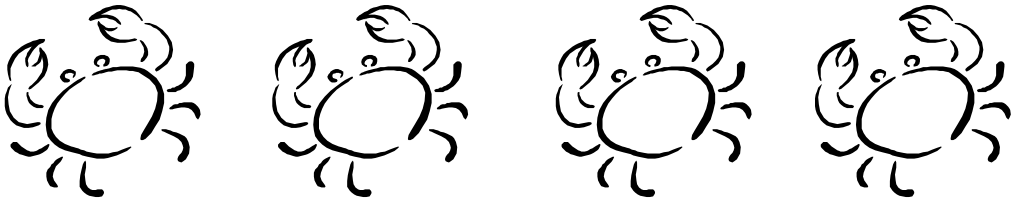	_____
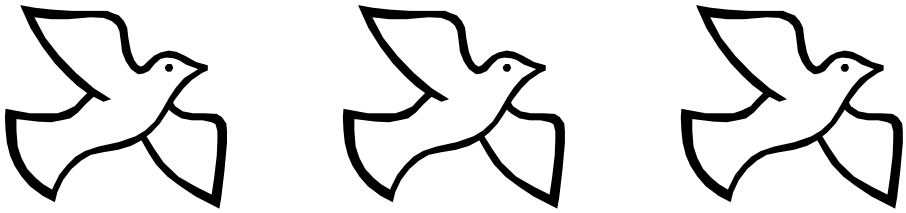	_____
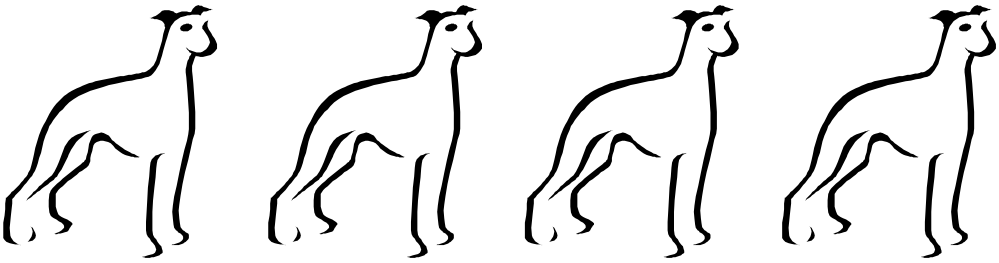	_____
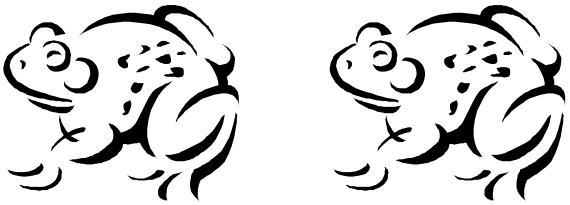	_____